Name:_____

# Rechte Winkel

1. Findest Du die rechten Winkel in den abgebildeten Figuren? Zeichne sie ein.

a)

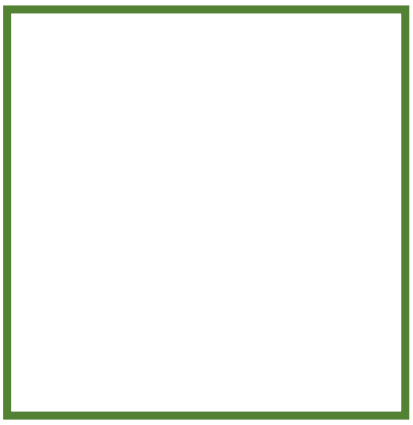

b)

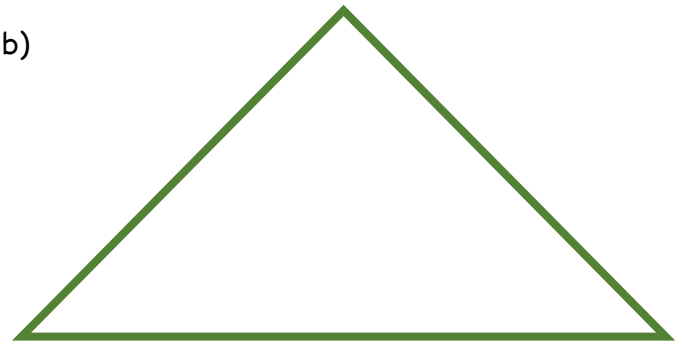

c)

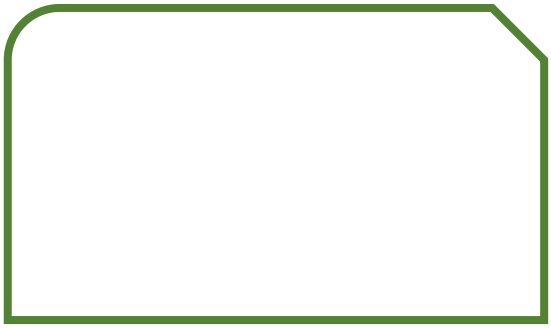

d)

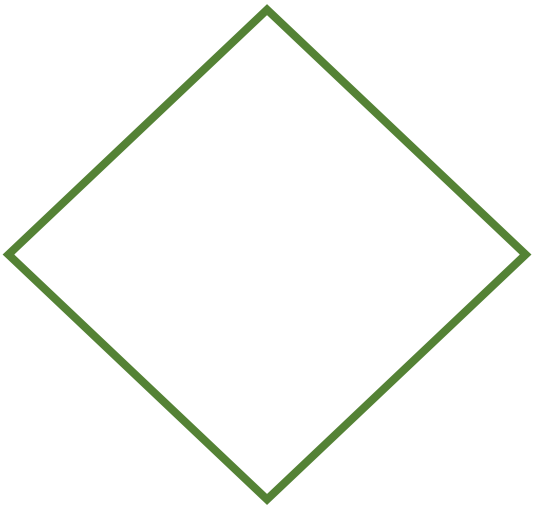

e)

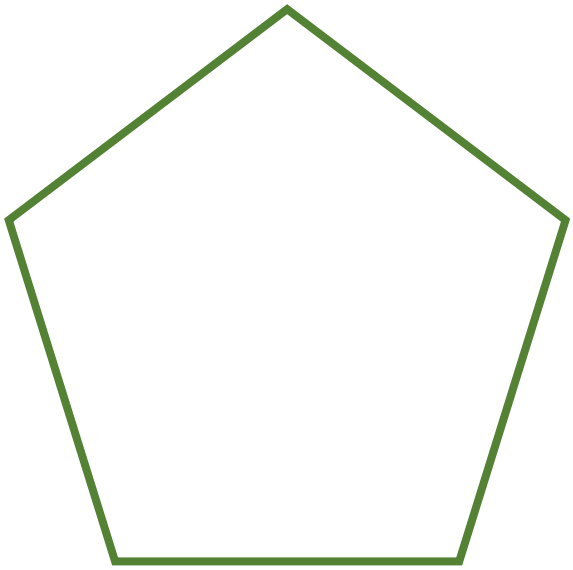

f)

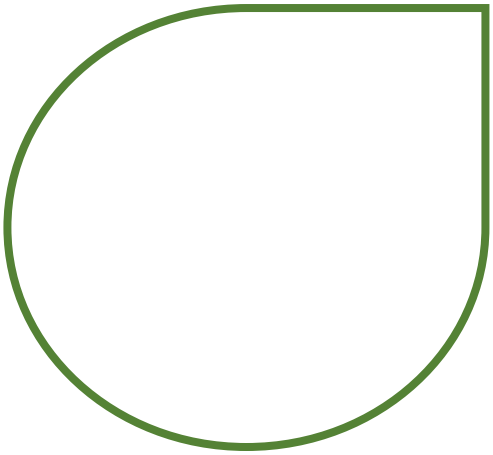